Name:_____ Date: _____ Period: A B C D E F

Transformations Review (from M1-123---M1-124)

REVIEW: **Describe a sequence of transformations that exhibits the congruence between each pair of figures.**

1.

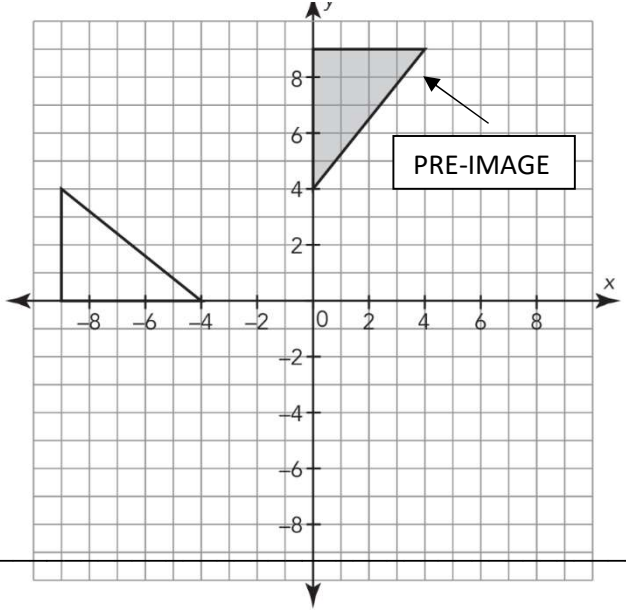

_____

_____

2.

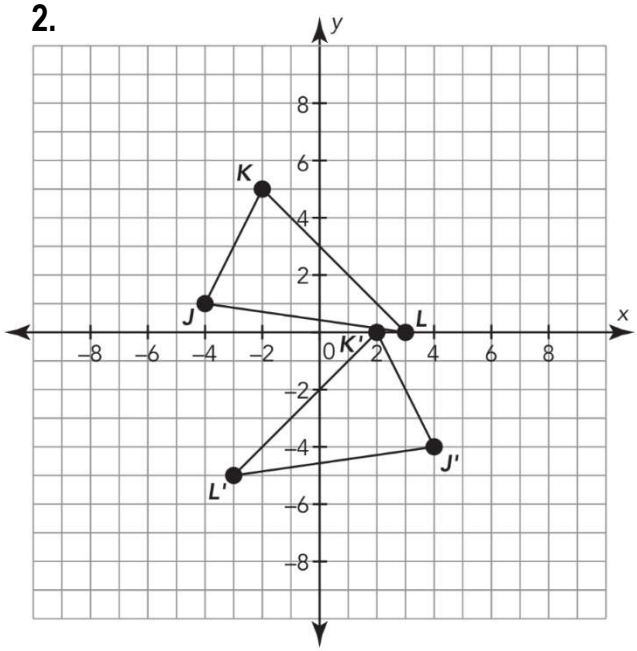

_____

_____

3.

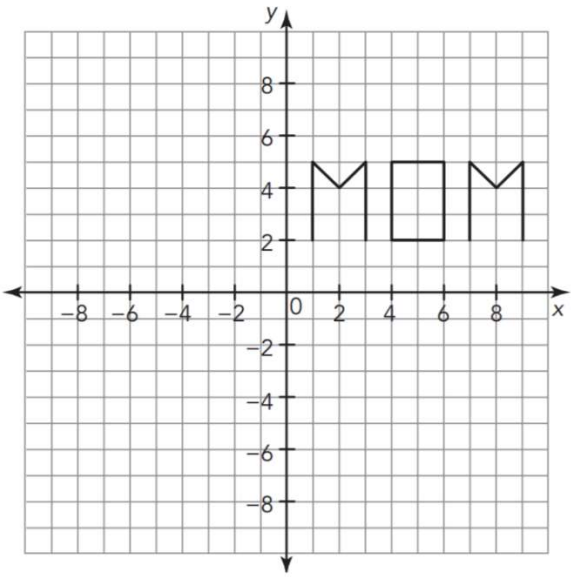

Use what you know about reflections to answer each question. Reflect the word MOM across the y-axis. Is it still a word?

4. The coordinates of the vertices of a hexagon are given. Write the coordinates of the hexagon reflected across the x-axis and across the y- axis.

Pre-Image	Reflection (over x-axis)	Reflection (over y-axis)
A (1, 6)		
B (3, 4)		
C (5, 6)		
D (5, 4)		
E (3, 2)		
F (1, 4)		